Match the fractions. One has been done for you. How many are unit fractions?

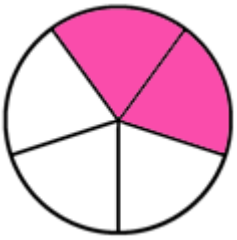		$\frac{2}{6}$
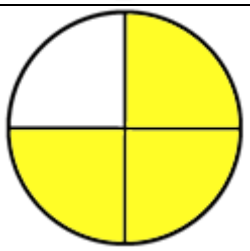		$\frac{2}{5}$
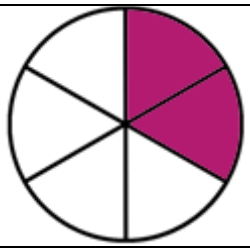		$\frac{1}{3}$
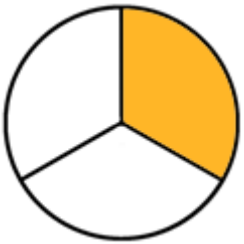		$\frac{3}{4}$
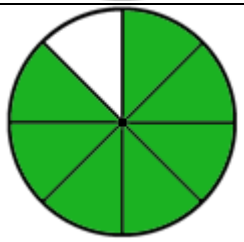		$\frac{1}{4}$
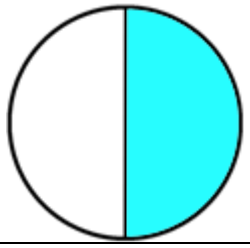		$\frac{7}{8}$
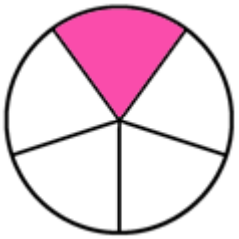		$\frac{1}{2}$
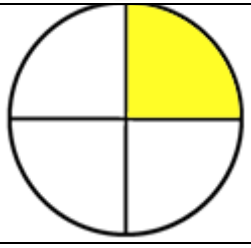		$\frac{1}{5}$